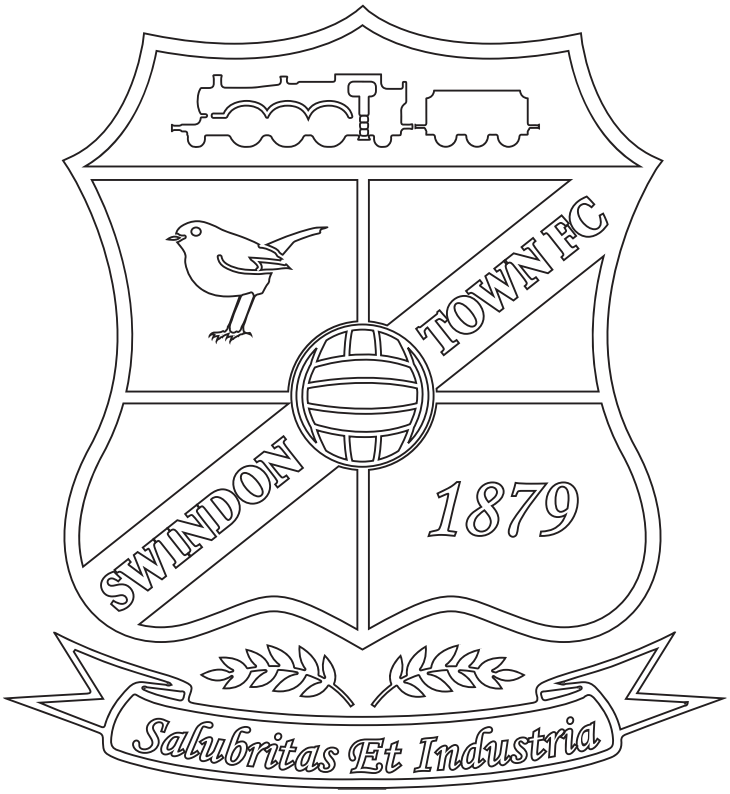

Swindon Town FC Community Foundation

KIDS ACTIVITY PACK

NAME

_____

AGE

_____

Eyes on the Ball: How many words from the world of football can you find?

J	U	Q	N	K	A	T	H	U	M	S	N	B	W	S
O	C	F	C	W	R	T	I	M	R	W	T	Q	U	S
M	D	Z	N	A	O	A	G	J	I	I	U	V	S	A
F	A	X	W	O	D	J	P	S	D	N	A	N	C	P
H	P	T	H	J	T	V	L	R	H	D	I	C	H	H
A	L	S	C	G	P	H	A	N	W	O	T	F	O	D
R	E	T	C	H	N	U	G	N	N	N	E	Z	O	L
V	D	G	S	R	U	I	G	I	C	R	V	C	L	U
U	A	E	N	C	L	A	N	J	L	E	U	B	W	M
C	S	S	T	R	O	H	S	I	S	D	D	T	C	M
R	T	C	O	J	A	Y	V	C	A	H	O	K	I	C
O	R	O	W	E	L	I	T	E	A	R	I	O	R	A
S	O	R	B	S	S	D	C	R	W	D	T	R	L	O
S	J	E	W	A	Z	G	O	A	L	O	G	T	T	F
Q	G	M	R	F	Y	V	C	L	U	B	O	H	E	J

CROSS
TRAINING
SCHOOL
CLUB
MATCH
PARK
TURN
SWINDON
ADVANCED
FLOODLIGHT
SHIRT
SHORTS
PASS
TOWN
GOAL
SHOOT
SCORE
ELITE
MINI
ASTRO

Can you fit some of the words from above in to the sentences below?

After finishing _____ on a Friday, I'm excited because tomorrow I'm going to watch _____ Town play. I love going to the County Ground on a _____ day. There is so much noise when Swindon _____ a _____. Before the game I'm hoping to get my own _____ with my name on the back, then I could wear it to the next after school _____!

DESIGN YOUR OWN KIT!

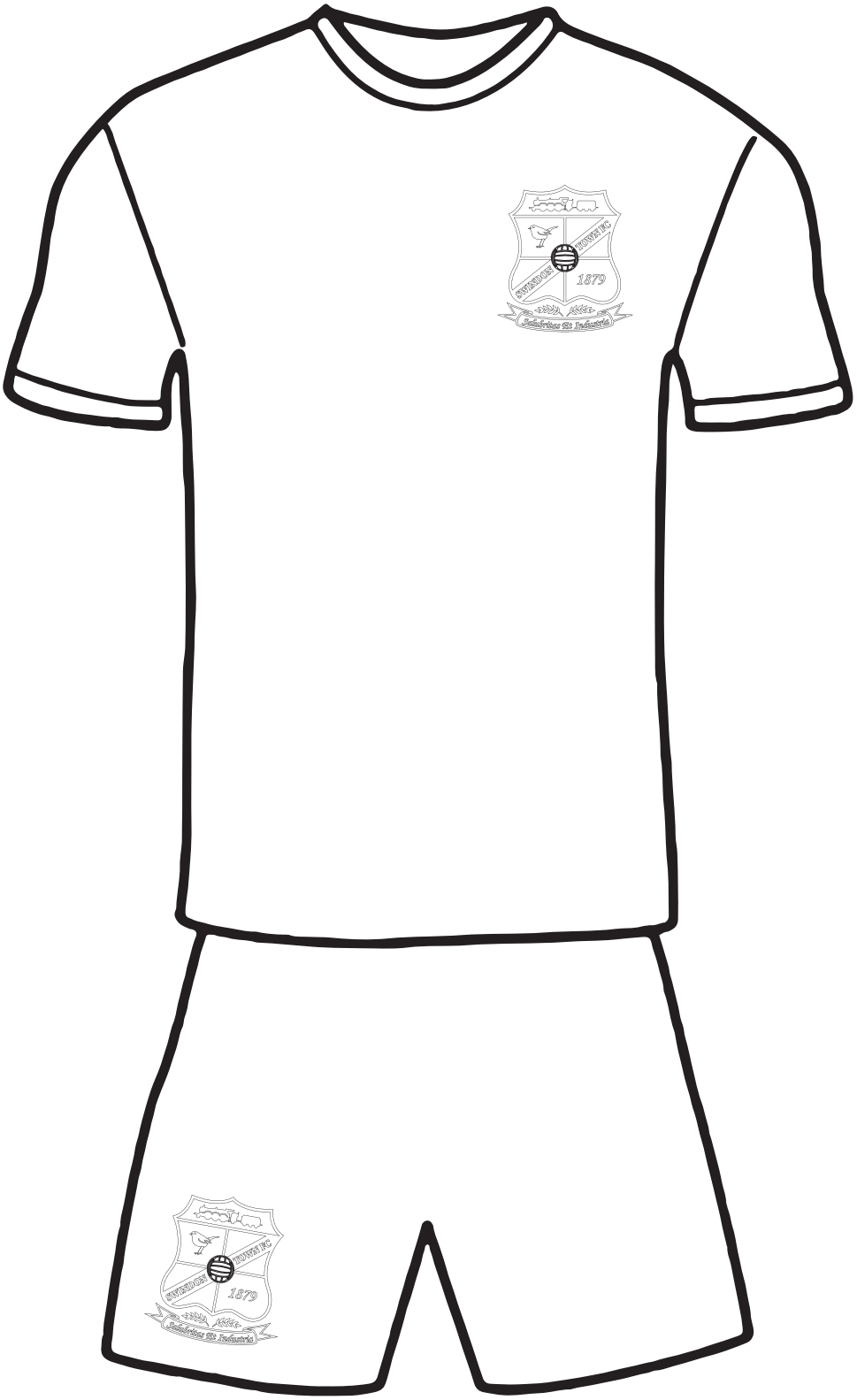

What amazing design can you come up with for a Swindon Town FC football kit?

Swindon Town FC
Community Foundation

MATHS

Swindon Town FC
Community Foundation

Below is list of results from six different football matches

SWINDON TOWN	3	-	1	GRIMSBY TOWN
TOTTENHAM HOTSPUR	0	-	1	NEWCASTLE UNITED
HULL CITY	0	-	4	LEEDS UNITED
LEICESTER CITY	5	-	0	NEWCASTLE UNITED
ROTHERHAM UNITED	2	-	2	AFC WIMBLEDON
SALFORD CITY	2	-	3	SWINDON TOWN

1. How many goals were scored by the home teams? ☐

2. How many goals were scored by the away teams? ☐

3. How many goals were scored in total? ☐

If a win is worth 3 POINTS, a draw is worth 1 POINT and a loss gets 0 POINTS then work out how many points each team would get from the above matches, and circle the team that won the most points!

Swindon Town	☐	Tottenham Hotspur	☐
Grimsby Town	☐	Newcastle United	☐
Leeds United	☐	Hull City	☐
Leicester City	☐	AFC Wimbledon	☐
Rotherham United	☐	Salford City	☐

SWINDON TOWN FC COMMUNITY FOUNDATION 2020

MATCH THE KITS!

Can you match the kit to the correct team? Draw a line from the shirt to the team name! Bonus challenge: Can you colour in each shirt the right colours?

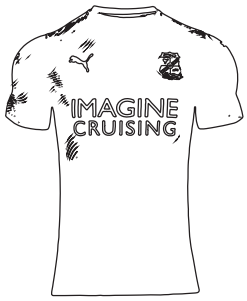

CAMBRIDGE UNITED

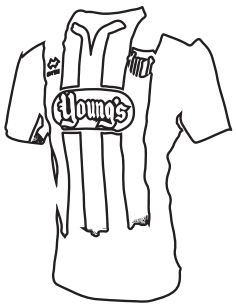

BRADFORD CITY

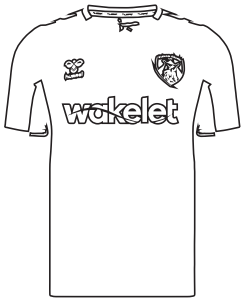

SWINDON TOWN

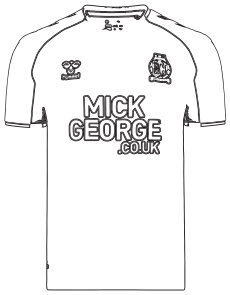

OLDHAM ATHLETIC

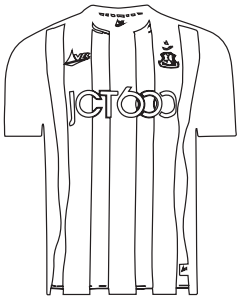

GRIMSBY TOWN

GUESS THE FOOTBALLERS

Can you guess who these Swindon Town FC Footballers are? Write their names underneath!

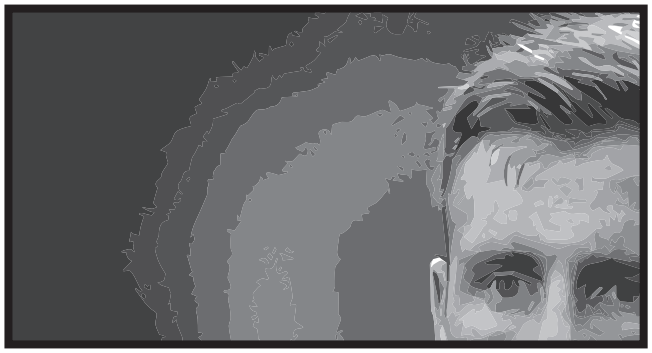

1. _____

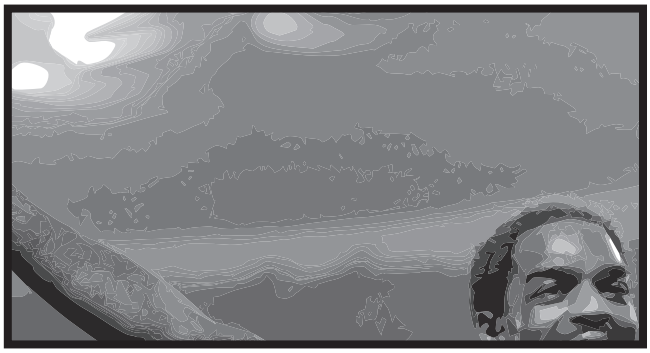

2. _____

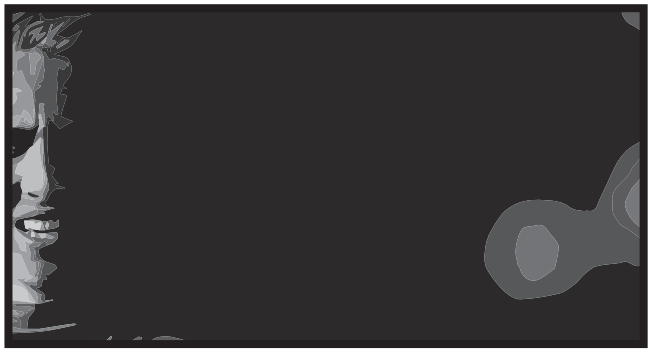

3. _____

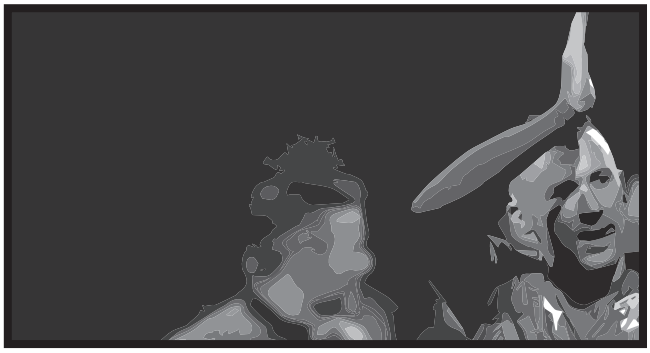

4. _____

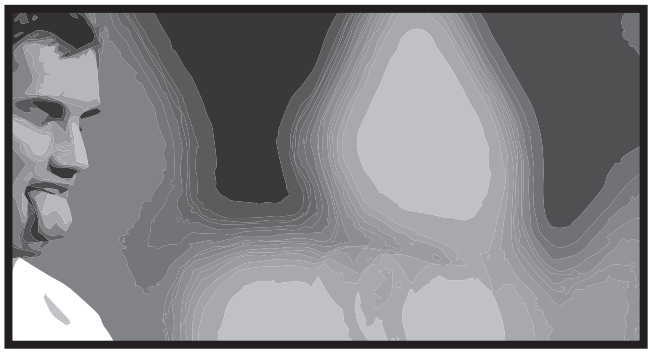

5. _____

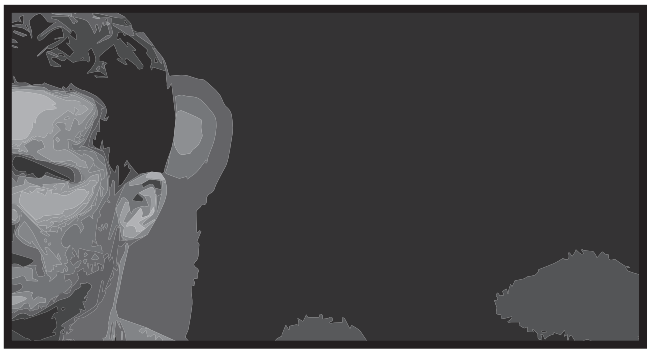

6. _____

Swindon Town FC
Community Foundation

COLOUR ROCKIN' ROBIN!

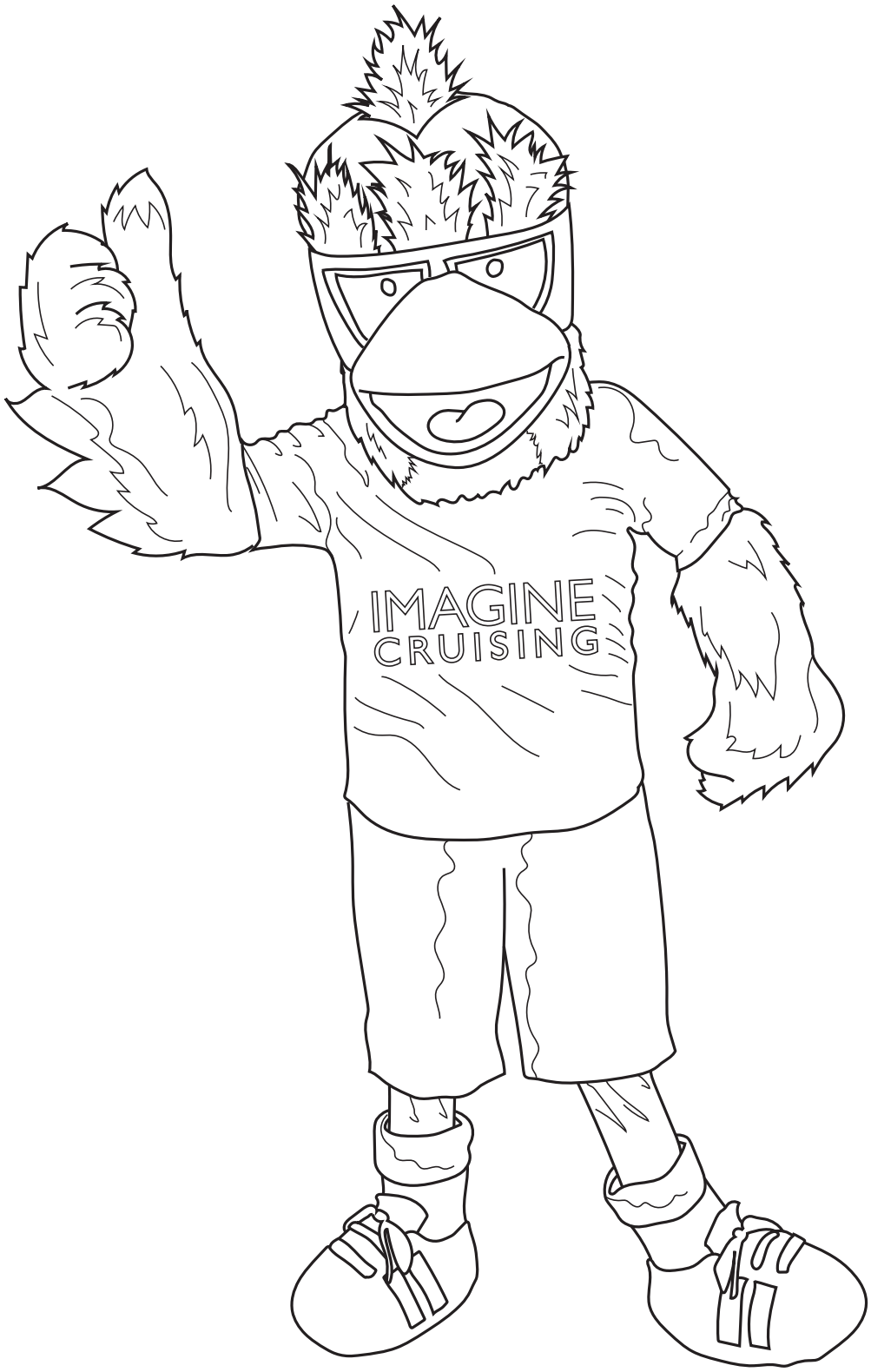

Swindon Town FC
Community Foundation

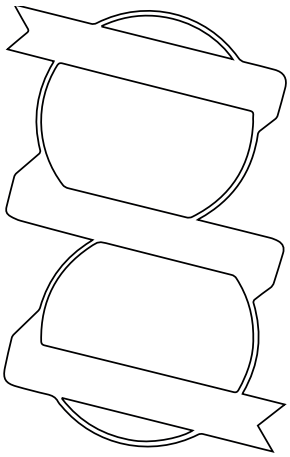

The words and pictures are all missing from these EFL club badges! Can you work out which team each badge belongs to? Bonus challenge: can you colour and draw the details missing from each badge?

1. _____

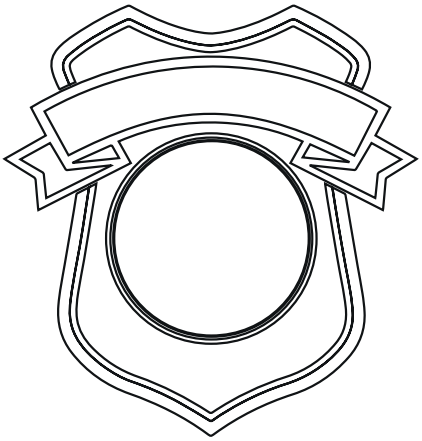

2. _____

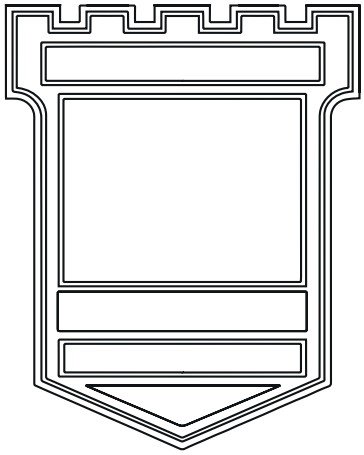

3. _____

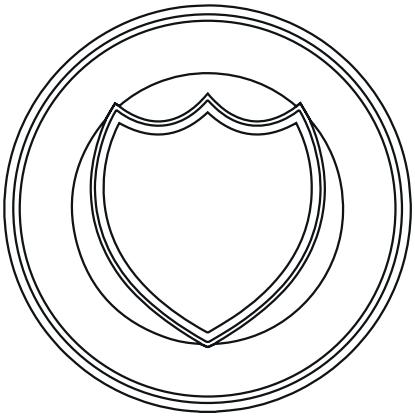

4. _____

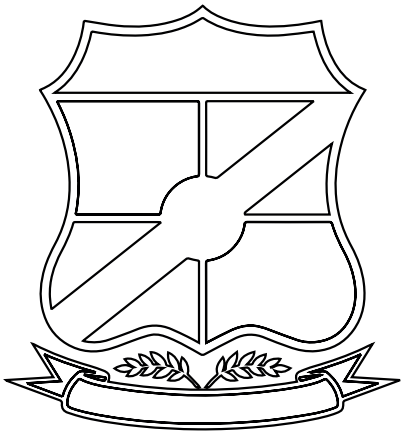

5. _____

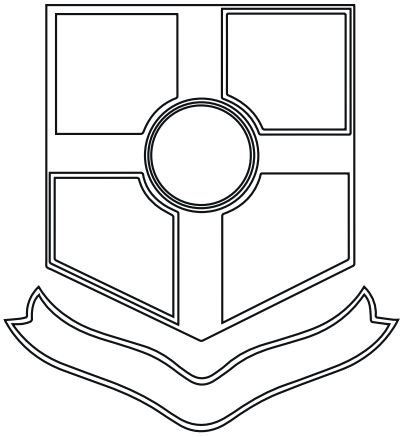

6. _____

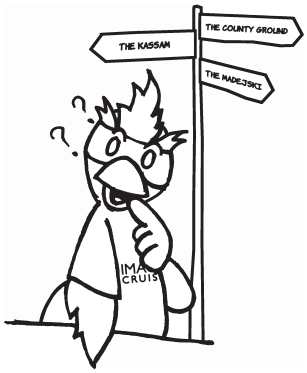

THE MAZE

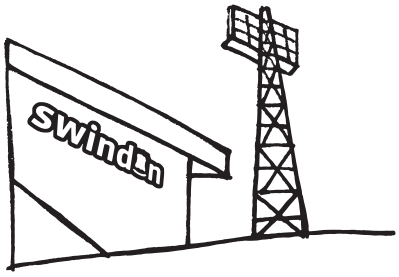

Can you help Rockin' Robin get back to the County Ground?

Did you help him get back safely?

DOT TO DOT

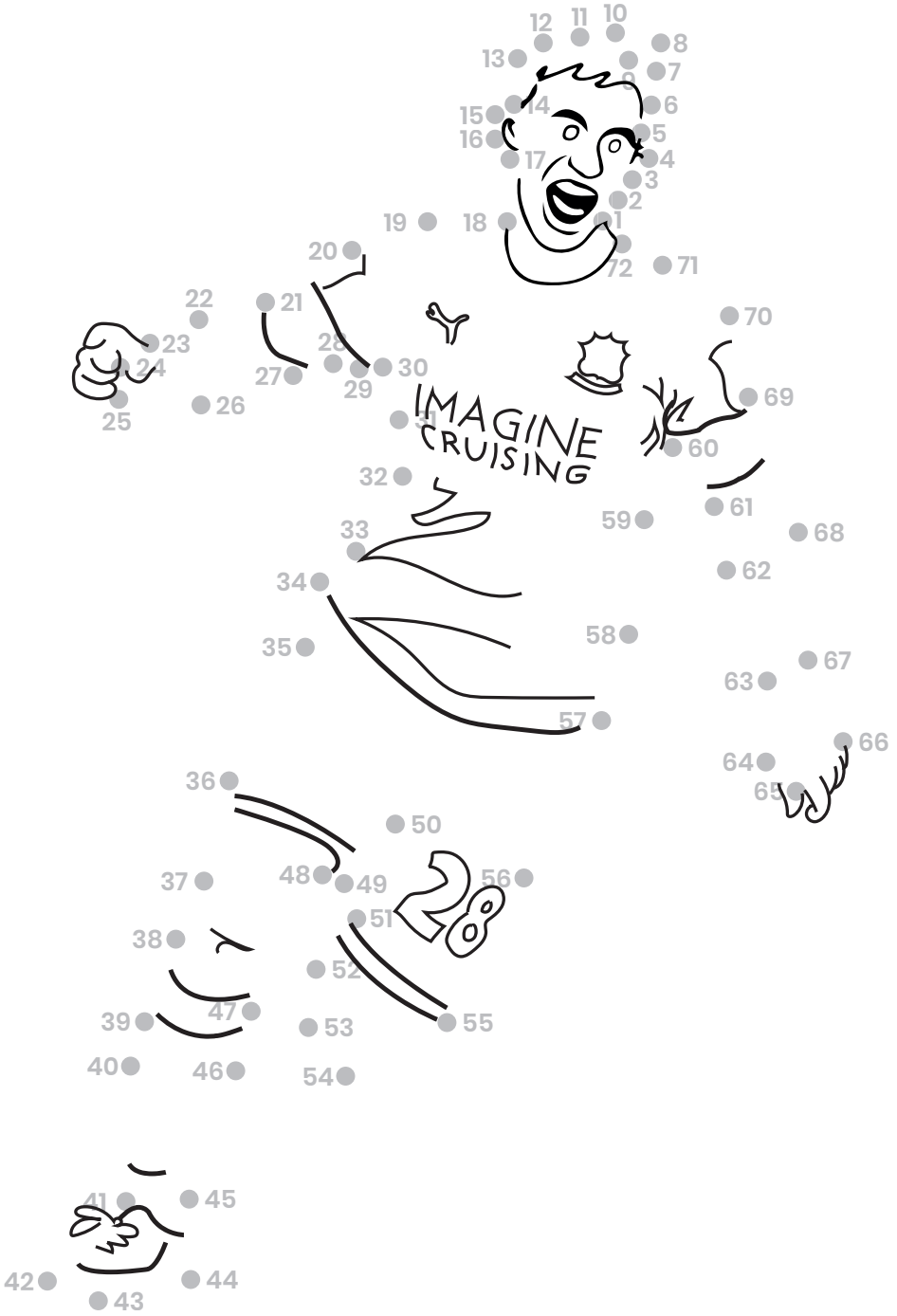

Can you complete the picture of the Ginger Pele by following the numbers? When you're finished write his name underneath the picture!

_____ _____

SPOT THE DIFFERENCE

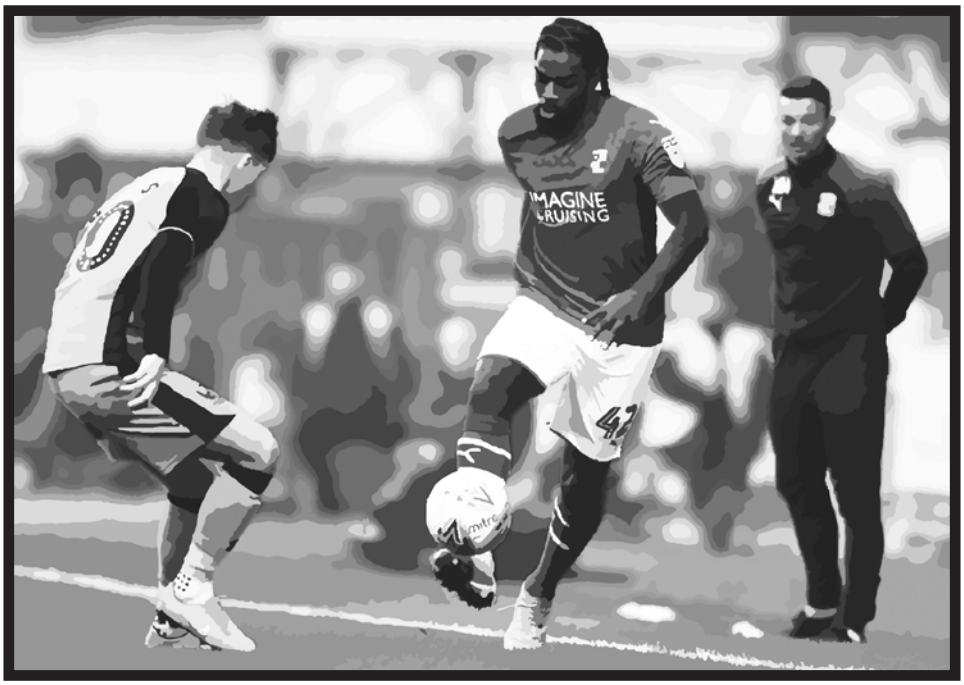

Can you find SIX differences between the two pictures of midfield powerhouse Anthony Grant?

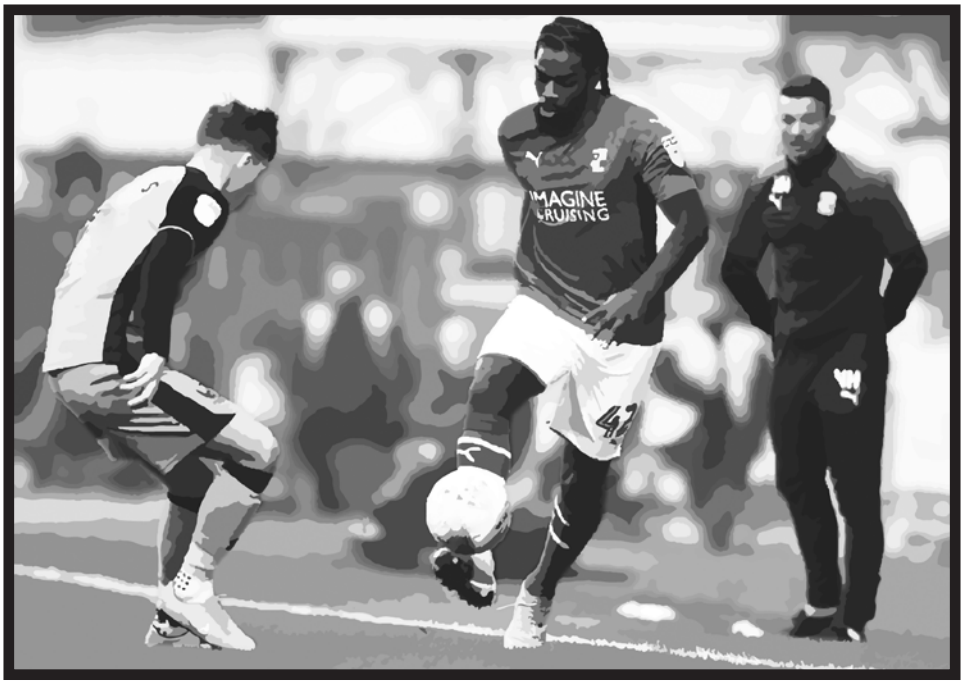

1. _____
2. _____
3. _____
4. _____
5. _____
6. _____

SAFARI SIX-A-SIDE!

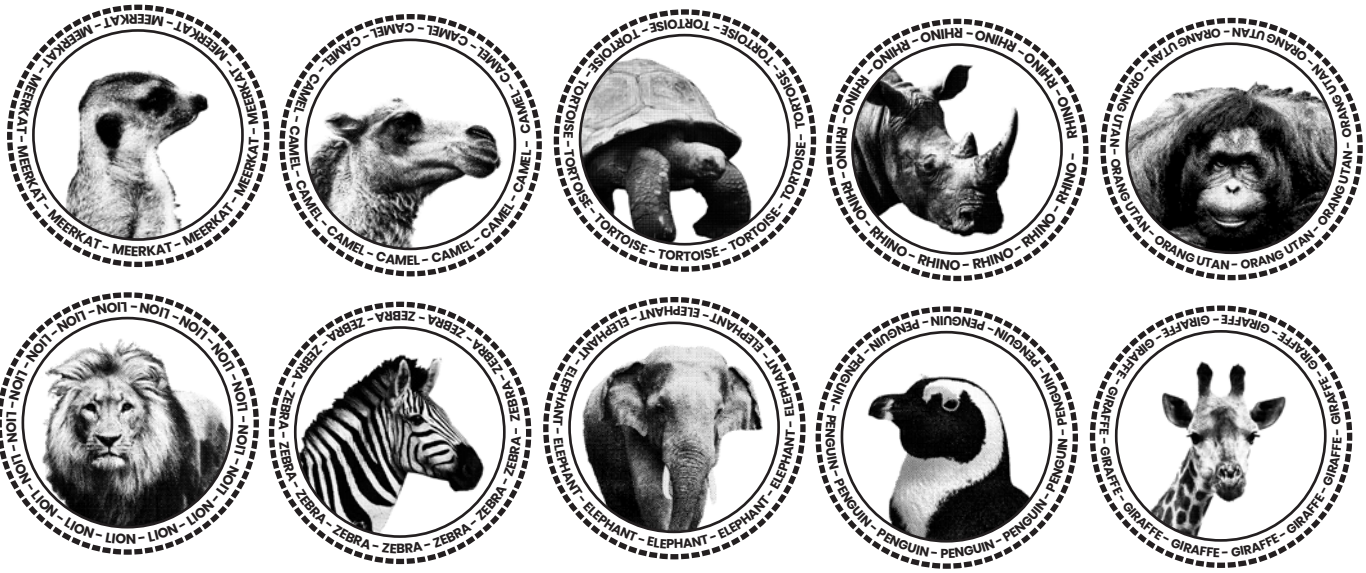

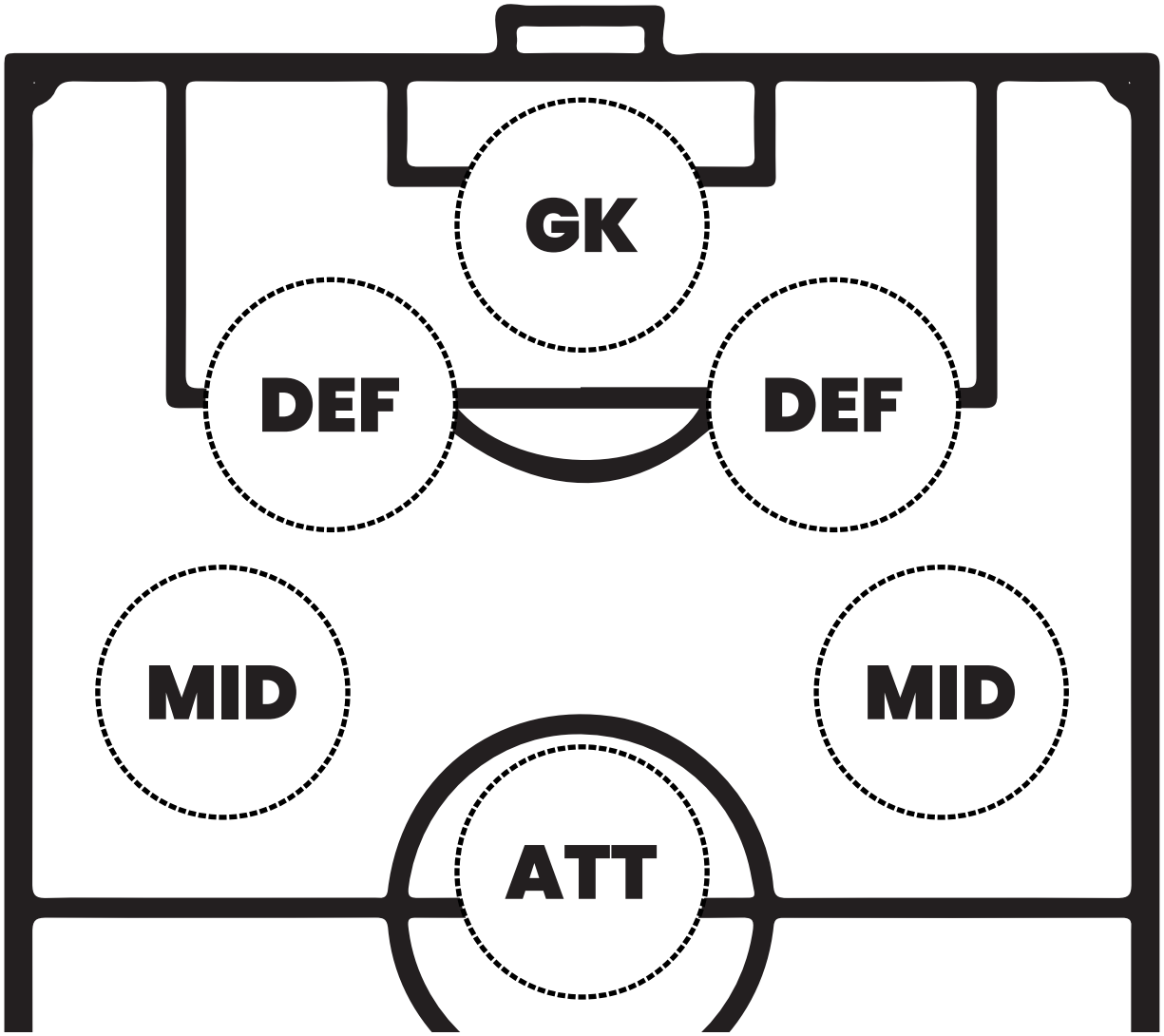

Choose your own six-a-side team from the animals below and cut and stick them into their positions on the pitch! How would an orang utan's long arms come in handy? What could go wrong with a rhino heading the ball? Think about what could make the other animals useful during a football match, and why you would put them in certain positions!

Swindon Town FC
Community Foundation

FOOTBALL GEOGRAPHY

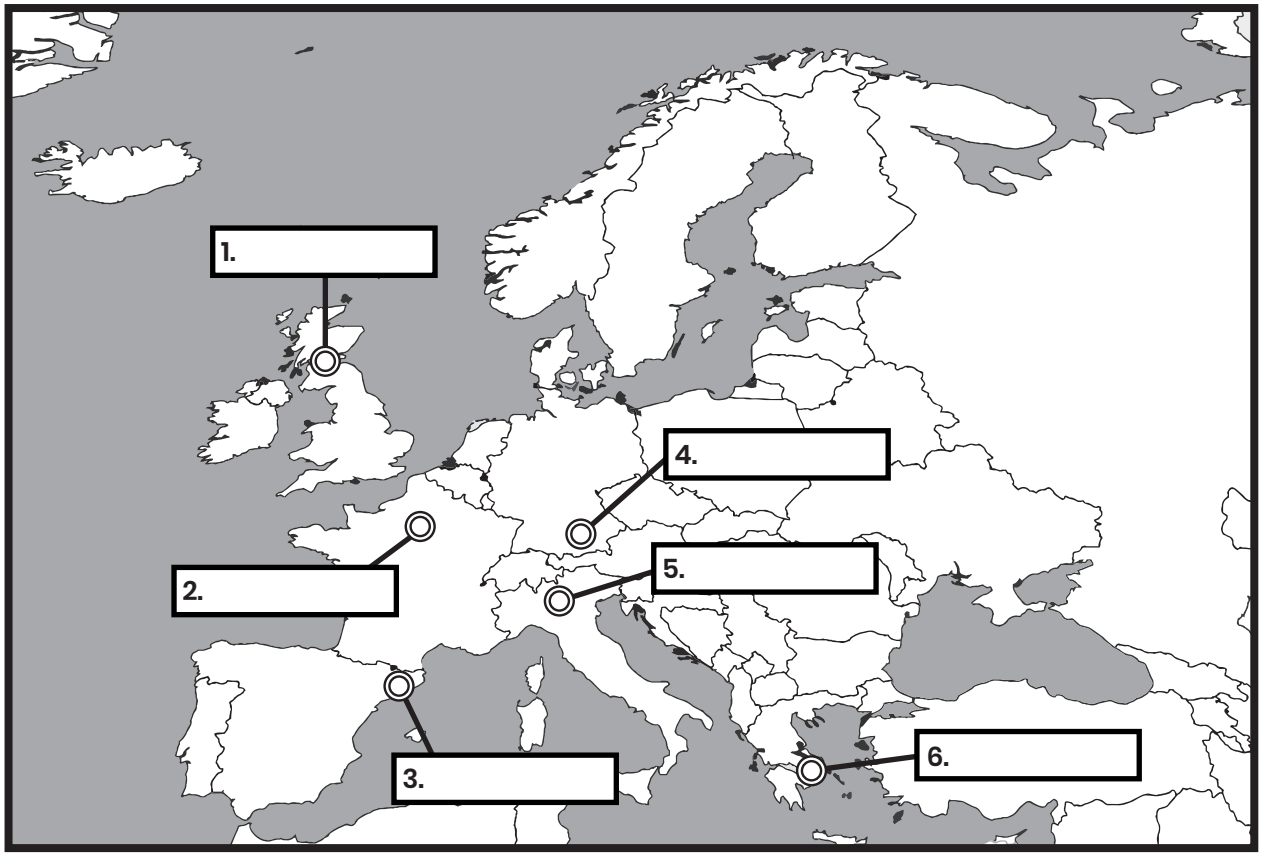

Swindon Town FC
Community Foundation

Can you find all of these European clubs on this map of Europe? Bonus challenge: can you write the name of the country they're in next to the team?

BARCELONA _____ **GLASGOW RANGERS** _____

PARIS SAINT GERMAIN _____ **OLYMPIACOS** _____

BAYERN MUNICH _____ **AC MILAN** _____

SOLUTIONS (USE A MIRROR TO SEE THE ANSWERS!)

EYES ON THE BALL

After finishing school on a Friday, I'm excited because tomorrow I'm going to watch Swindon Town play. I love going to the County Ground on a match day. There is so much noise when Swindon score a goal. Before the game I'm hoping to get my own shirt with my name on the back, then I could wear it to the next after school club!

MATHS

1. Twelve
2. Eleven
3. Twenty-Three

Swindon - 6, Grimsby - 0, Leeds - 3, Leicester - 3, Rotherham - 1, Tottenham - 0, Newcastle - 3, Hull - 0, Wimbledon - 1, Salford, 0. Swindon won the most points!

MATCH THE KITS

GUESS THE FOOTBALLERS

1. Eoin Doyle 2. Anthony Grant 3. Steven Benda 3. Paul Caddis 4. Jerry Yates 5. Mathieu Baudry

CLUB BADGES

1. Birmingham City FC
2. Cardiff City FC
3. Ipswich Town FC
4. Portsmouth FC
5. Swindon Town FC
6. Tranmere Rovers FC

DOT TO DOT

SPOT THE DIFFERENCE

THE MAZE

FOOTBALL GEOGRAPHY

1. Glasgow Rangers (Scotland, UK)
2. Paris St. Germain (France) 3. Barcelona (Spain)
4. Bayern Munich (Germany) 5. AC Milan (Italy)
6. Olympiacos (Greece)

How well did you do? Make sure you let us know on our Facebook and Twitter - @STFCfoundation!